




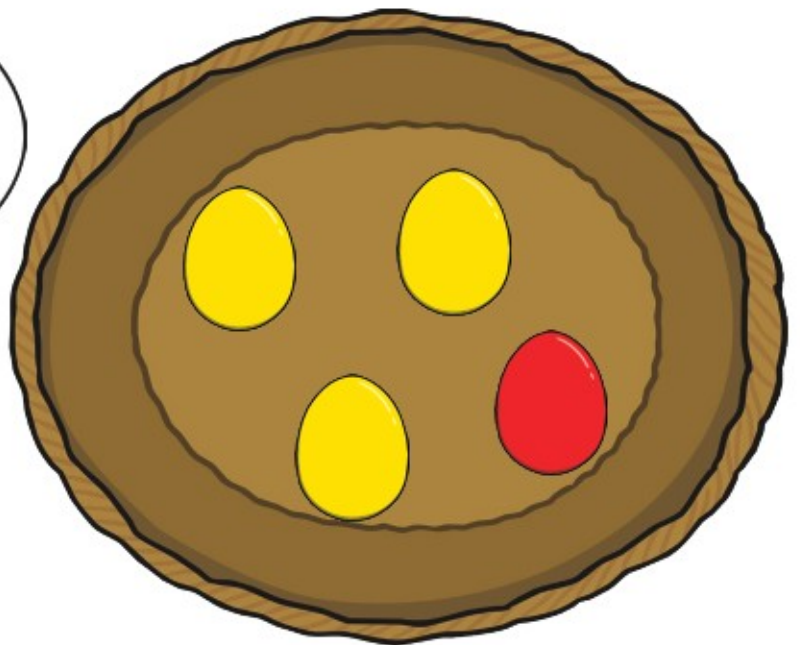
How many
Easter eggs are in
the basket?



$$\text{pink egg} \square + \text{purple egg} \square = \square$$




How many
Easter eggs are in
the basket?



$$\text{red egg} \square + \text{yellow egg} \square = \square$$



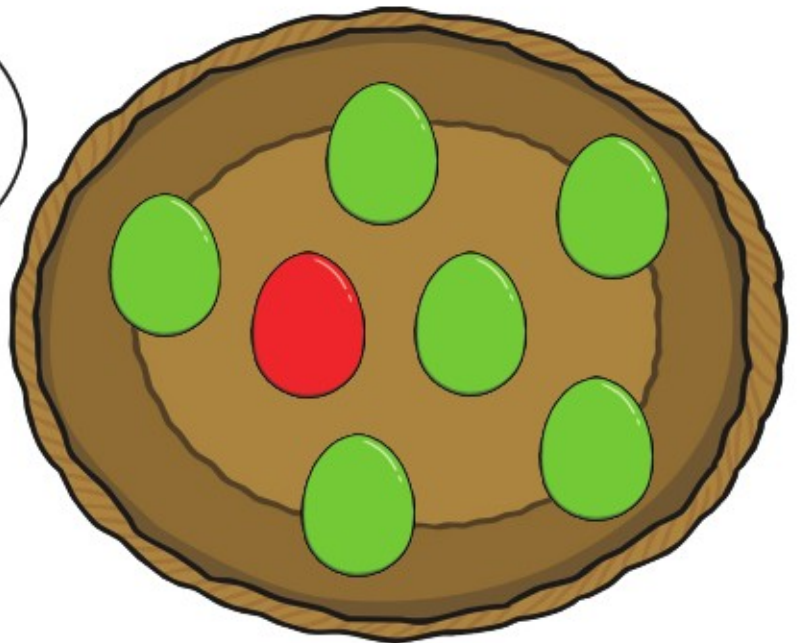
How many
Easter eggs are in
the basket?



$$\text{pink egg} \square + \text{blue egg} \square = \square$$



How many
Easter eggs are in
the basket?



$$\text{green egg} \square + \text{red egg} \square = \square$$