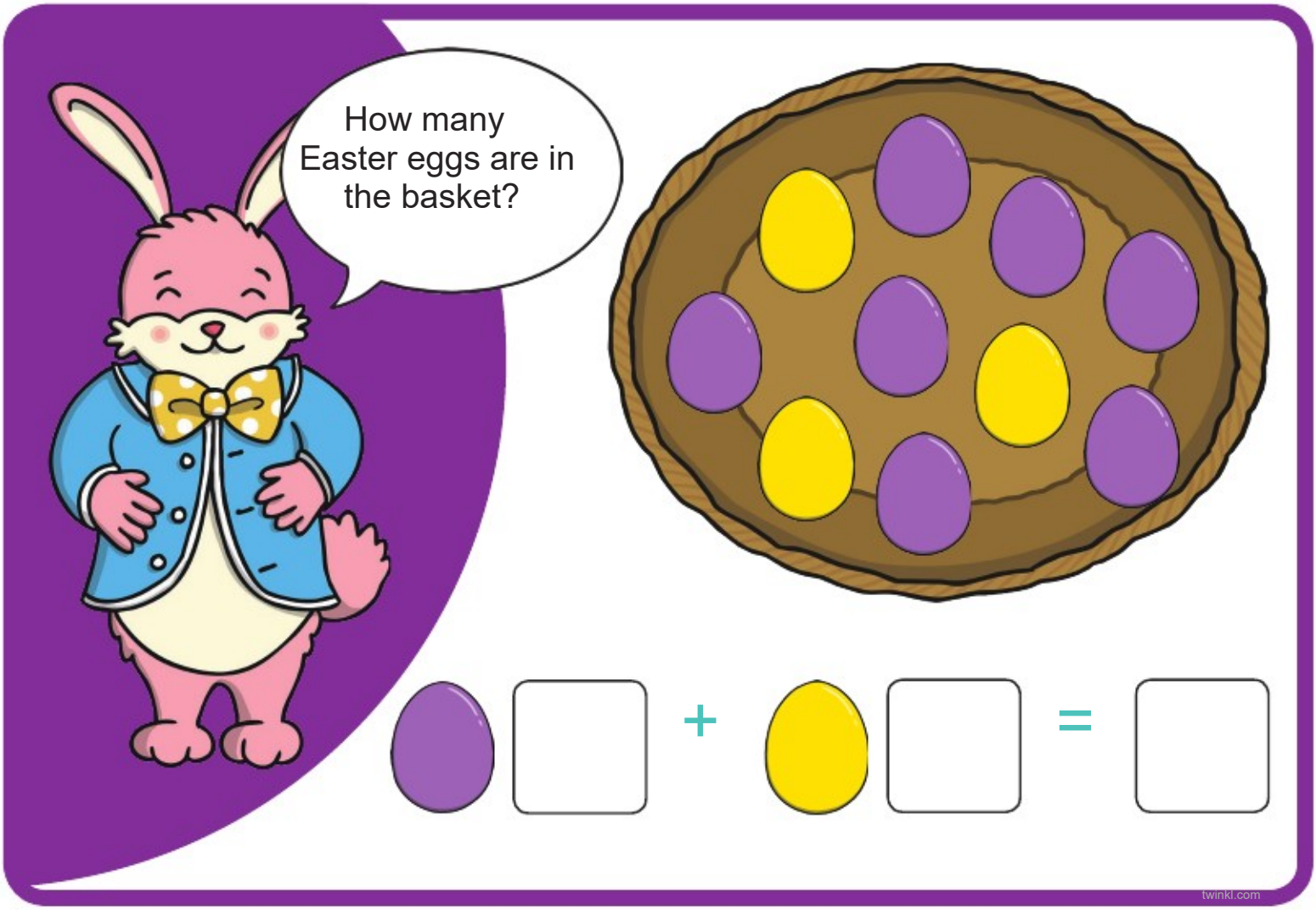

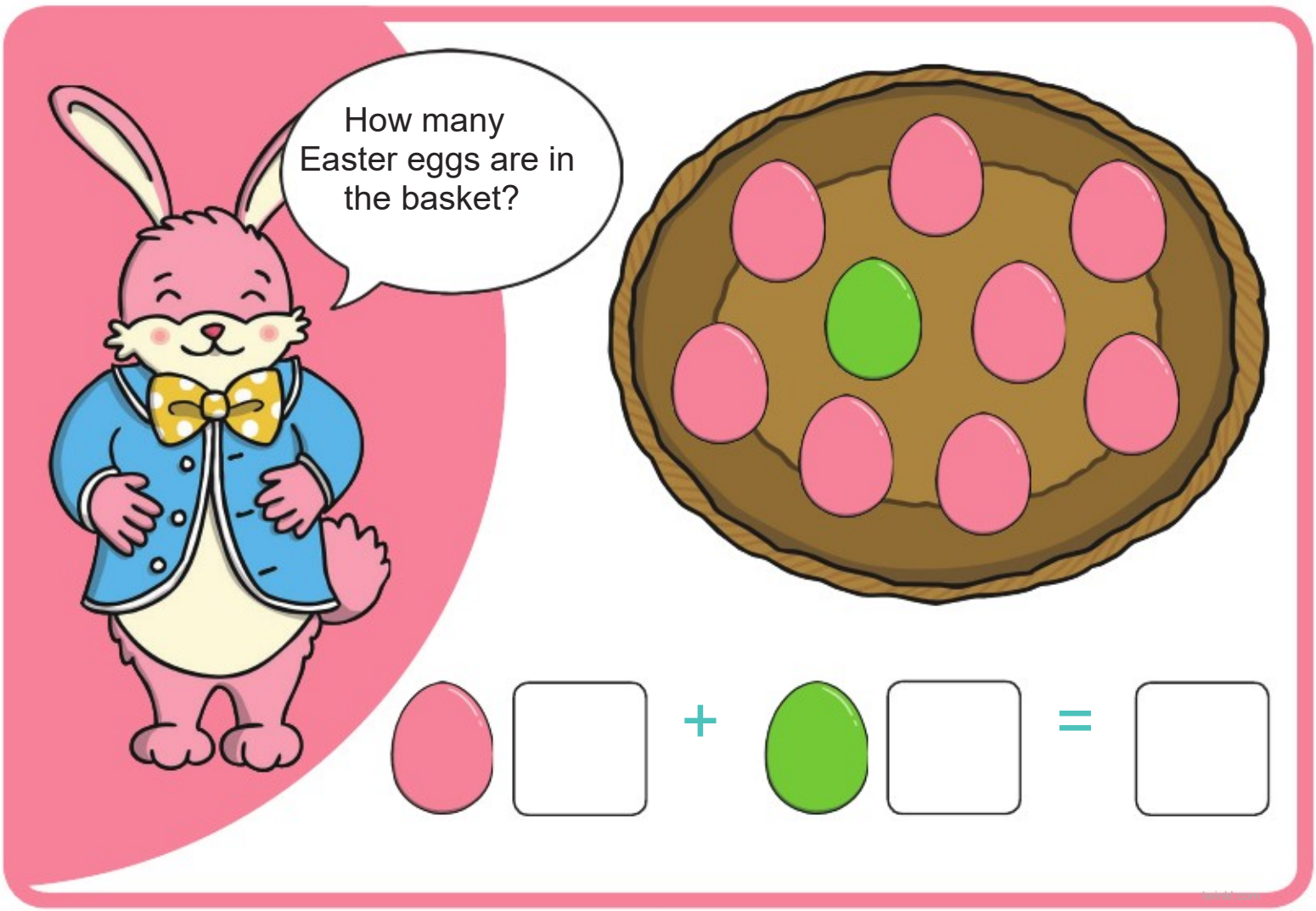

How many Easter eggs are in the basket?
+
=
twinkl.com

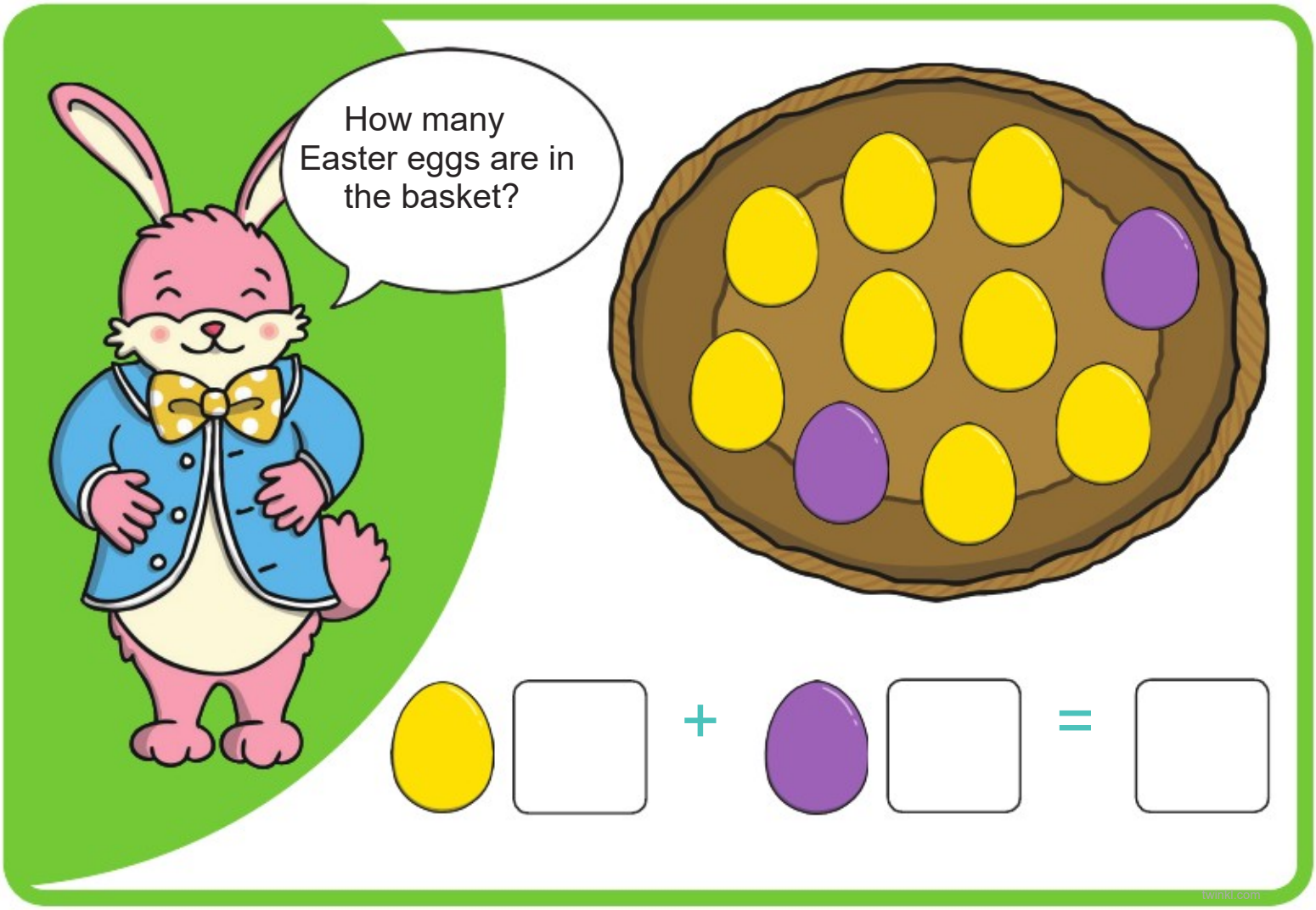

How many Easter eggs are in the basket?
+
=

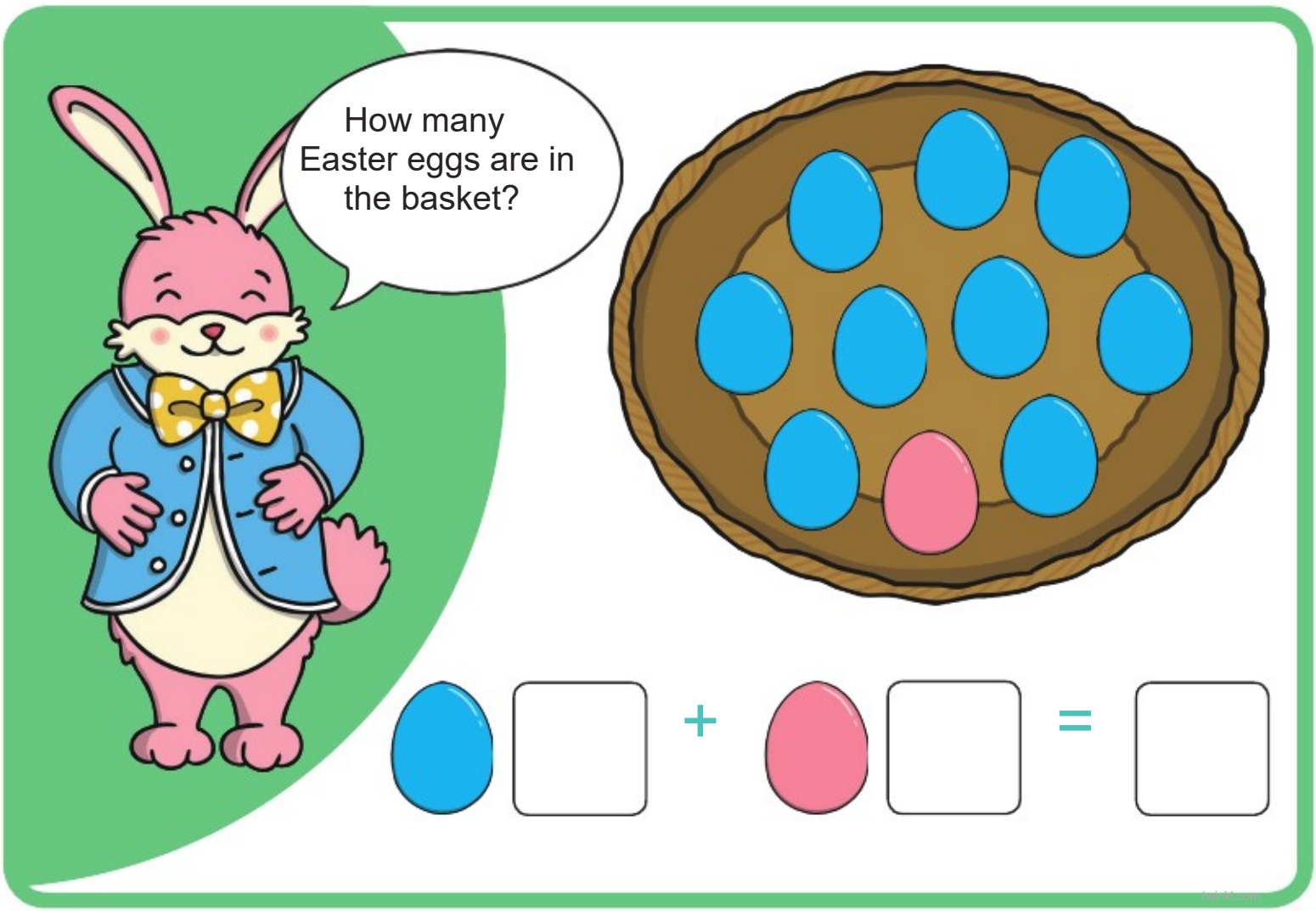

How many Easter eggs are in the basket?
+
=

How many Easter eggs are in the basket?
+
=